PROVINHA BRASIL

Avaliando a alfabetização

CADERNO DO ALUNO

MATEMÁTICA • TESTE 1

2011

NOME:

INEP
PDE
Ministério da Educação
GOVERNO FEDERAL BRASIL PAÍS RICO É PAÍS SEM POBREZA

- Presidência da República Federativa do Brasil
- Ministério da Educação
- Secretaria Executiva
- Presidência do Instituto Nacional de Estudos e Pesquisas Educacionais Anísio Teixeira
- Diretoria de Avaliação da Educação Básica

PROVINHA BRASIL

SEGUNDO SEMESTRE - 2011

Questão Exemplo

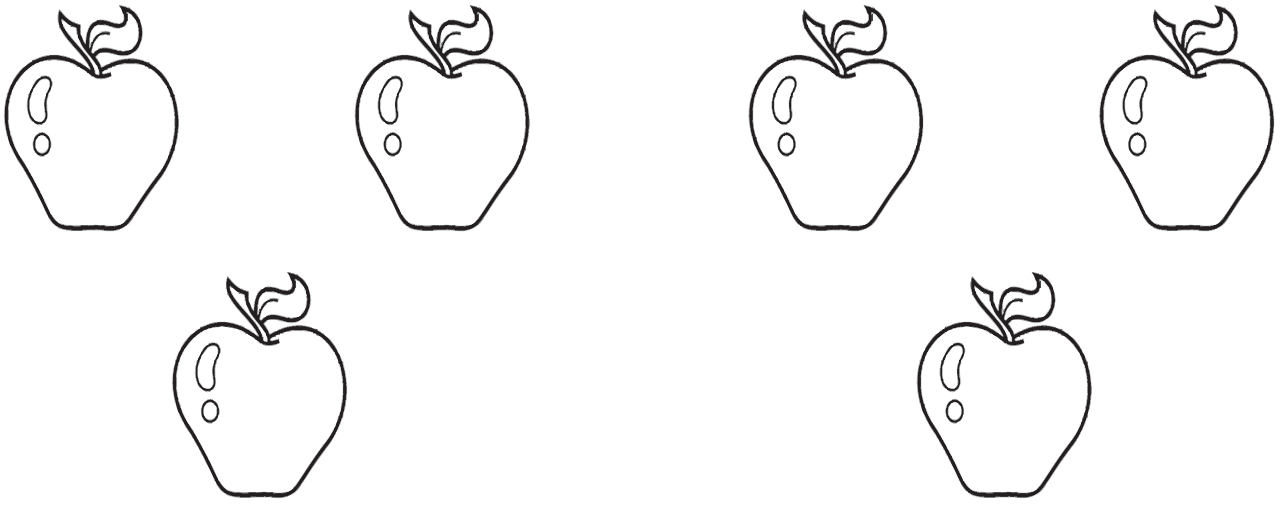

☐ 2

☐ 3

☐ 5

☐ 6

Questão 01

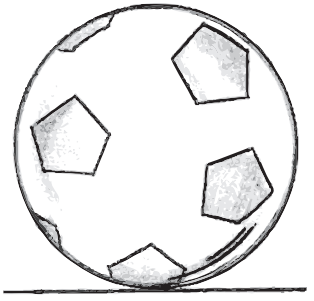

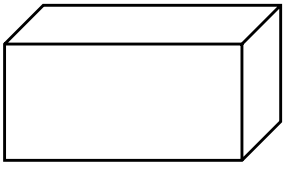

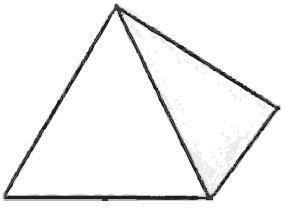

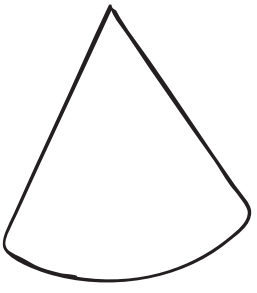

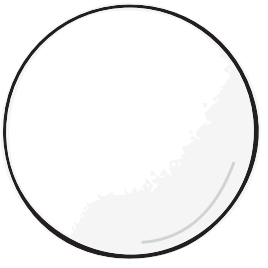

Questão 02

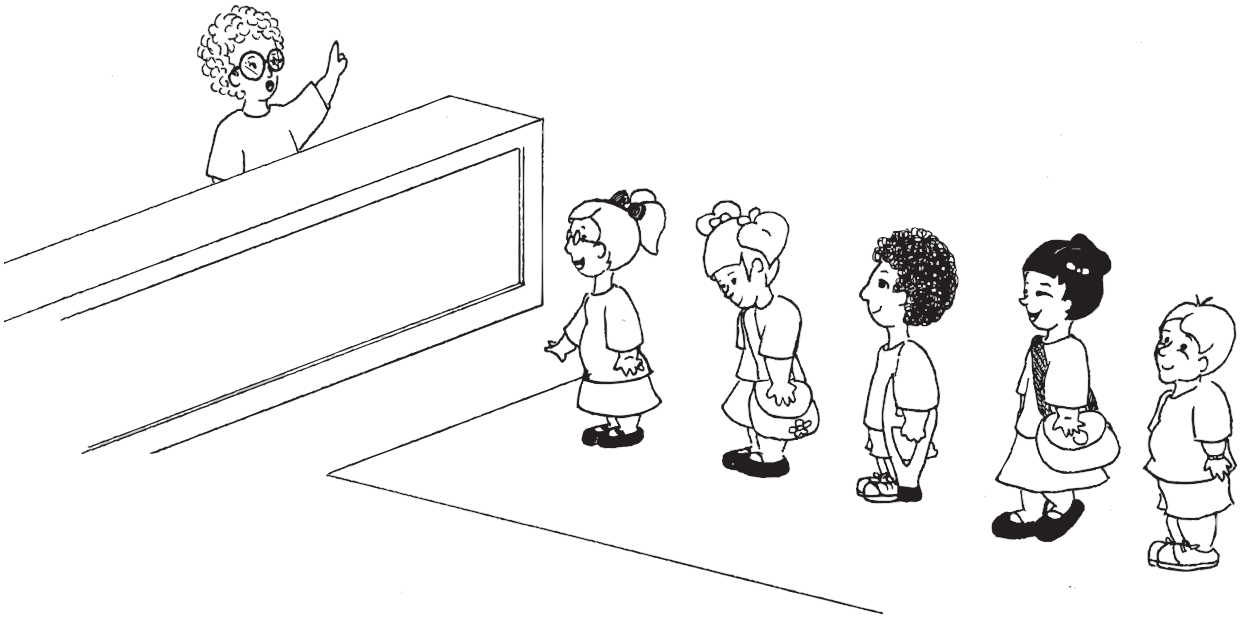

☐ 4

☐ 5

☐ 6

☐ 7

Questão 03

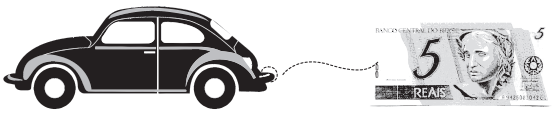

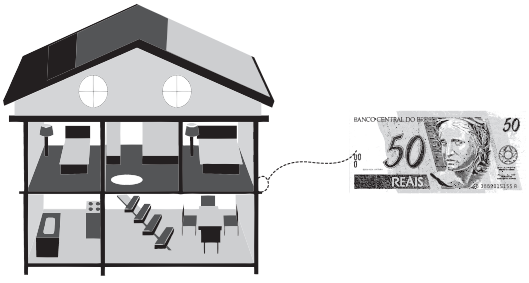

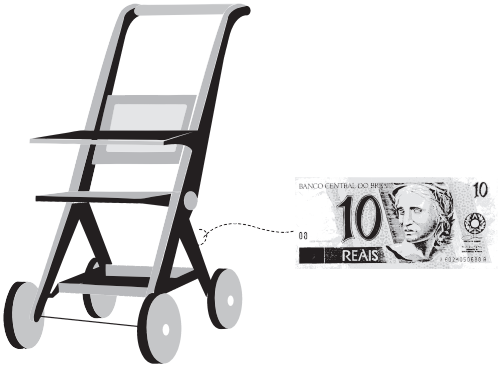

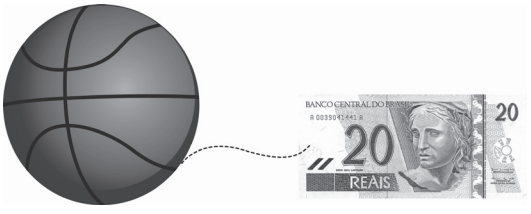

Questão 04

COLEÇÃO DE BRINQUEDOS

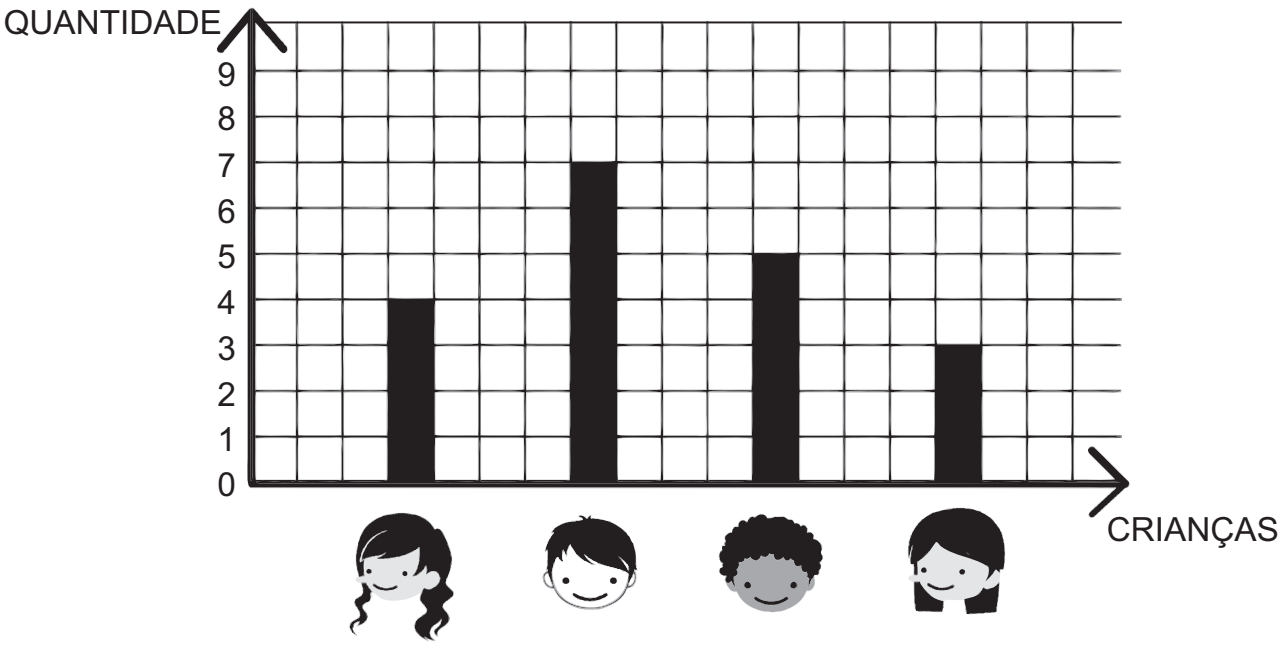

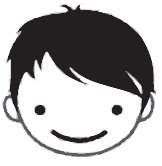

☐

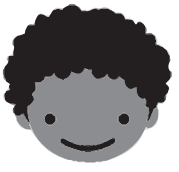

☐

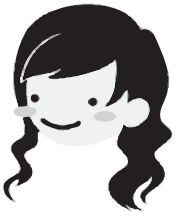

☐

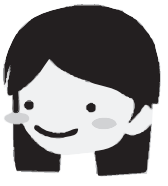

☐

Questão 05

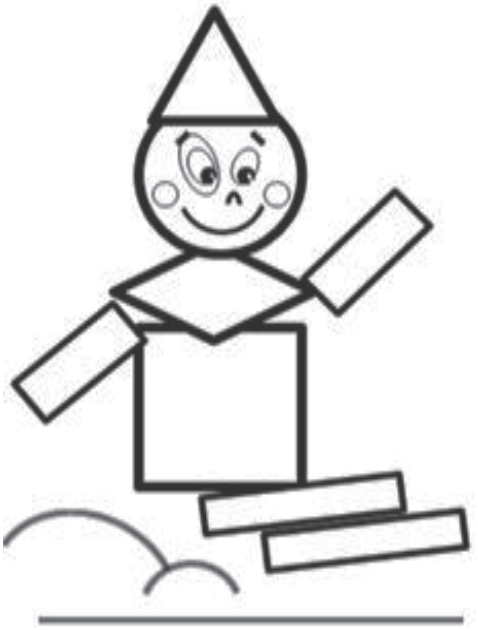

☐ 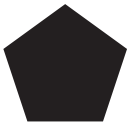

☐ 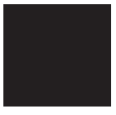

☐ 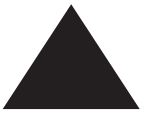

☐ 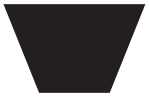

Questão 06

Preços do Mercado

Produto	Preço em reais
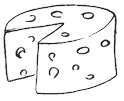	**9 reais**
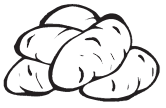	**5 reais**
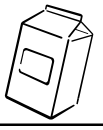	**4 reais**
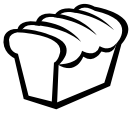	**6 reais**

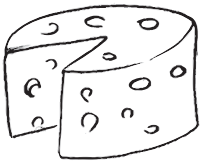

☐

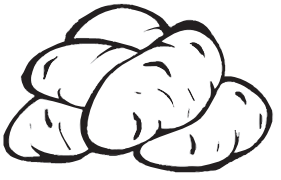

☐

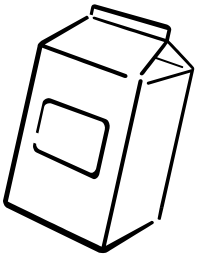

☐

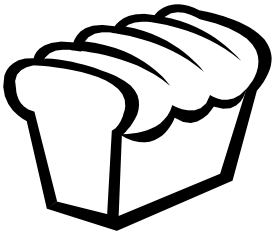

☐

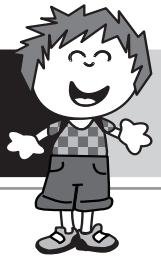

Questão 07

CAIO TEM 4 GATINHOS E MARIA TEM 3.

QUANTOS GATINHOS ELES TÊM JUNTOS?

☐ 1

☐ 4

☐ 3

☐ 7

Questão 08

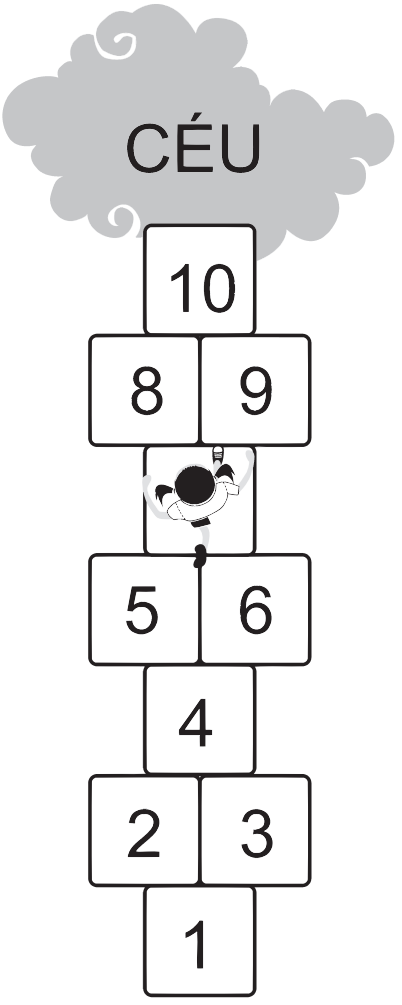

☐ 1

☐ 5

☐ 6

☐ 7

Questão 09

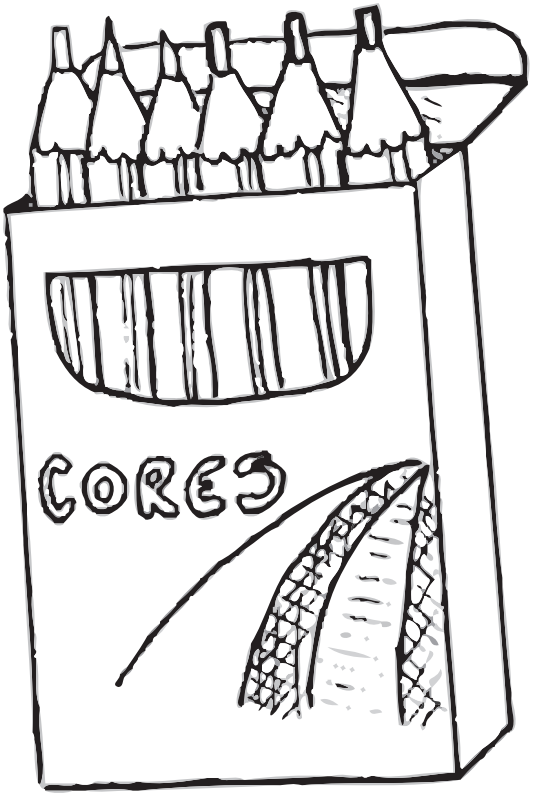

☐ 2

☐ 4

☐ 6

☐ 8

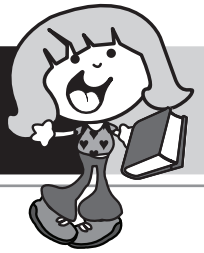

Questão 10

NO SÍTIO DE DONA BENTA, HAVIA 10 GALINHAS.

ELA DEU 3 DELAS PARA TIA NASTÁCIA.

COM QUANTAS GALINHAS DONA BENTA FICOU?

- [ ] 13
- [ ] 10
- [ ] 7
- [ ] 3

Questão 11

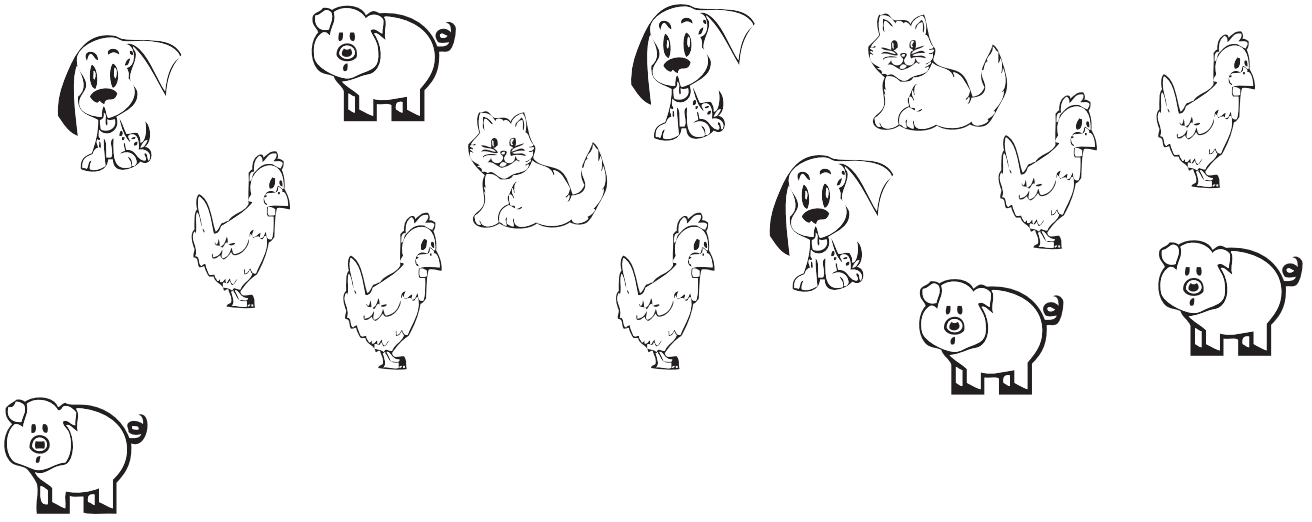

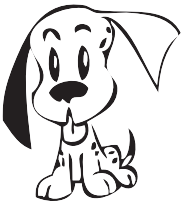

☐

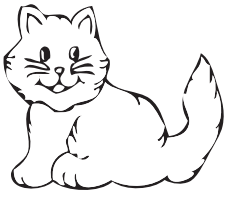

☐

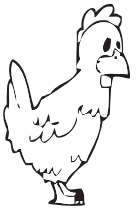

☐

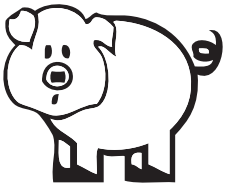

☐

Questão 12

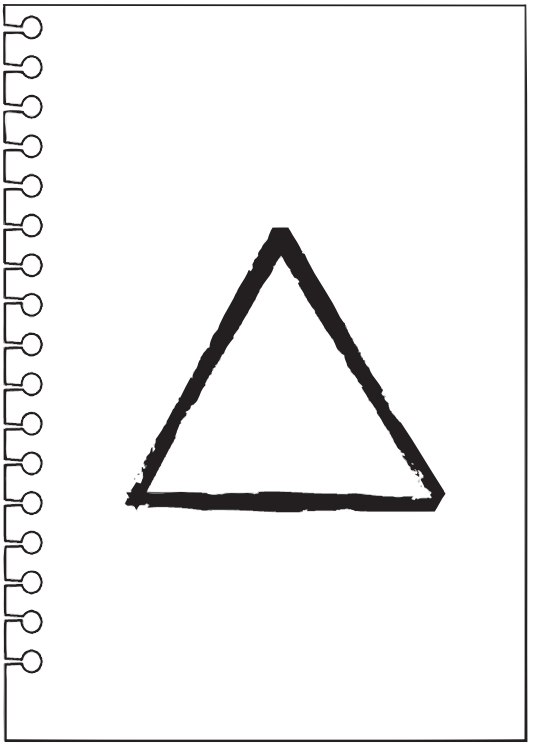

☐ CÍRCULO

☐ QUADRADO

☐ TRIÂNGULO

☐ RETÂNGULO

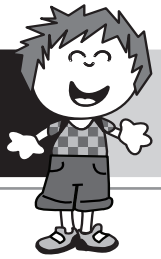

Questão 13

☐ 502

☐ 205

☐ 52

☐ 25

Questão 14

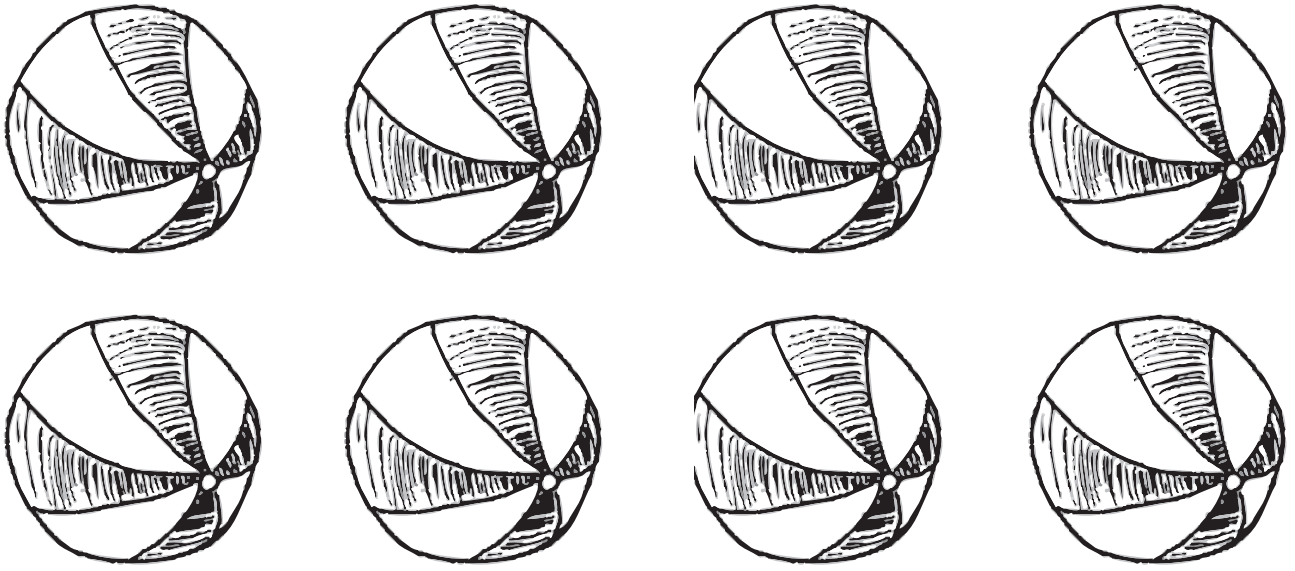

☐ 2

☐ 3

☐ 4

☐ 5

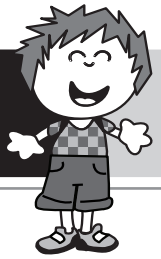

Questão 15

ZECA TEM 12 FIGURINHAS.

PAULO TEM 9 FIGURINHAS.

QUANTAS FIGURINHAS PAULO PRECISA GANHAR PARA FICAR COM A MESMA QUANTIDADE DE FIGURINHAS DE ZECA?

- ☐ 3
- ☐ 6
- ☐ 9
- ☐ 12

Questão 16

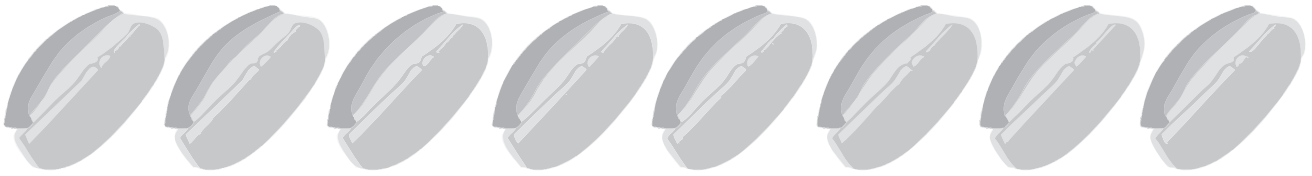

- ☐ 4
- ☐ 8
- ☐ 10
- ☐ 16

Questão 17

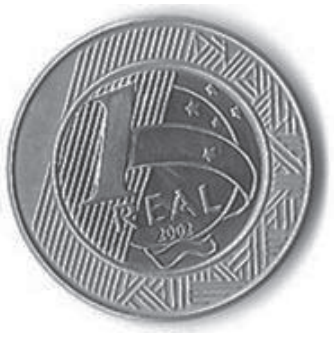
1
REAL
2001

☐ 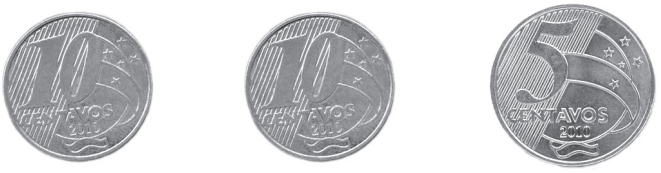
10
CENTAVOS
2009
10
CENTAVOS
2009
50
CENTAVOS
2009

☐ 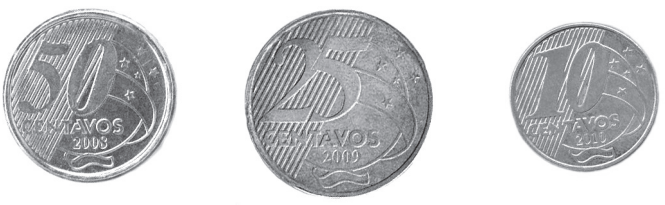
50
CENTAVOS
2009
25
CENTAVOS
2009
10
CENTAVOS
2009

☐ 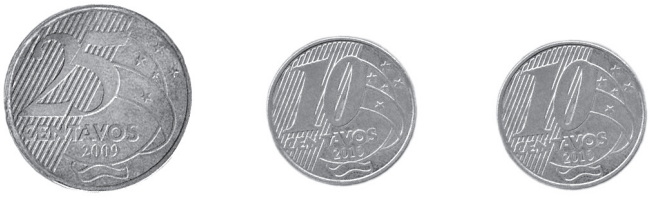
25
CENTAVOS
2009
10
CENTAVOS
2009
10
CENTAVOS
2009

☐ 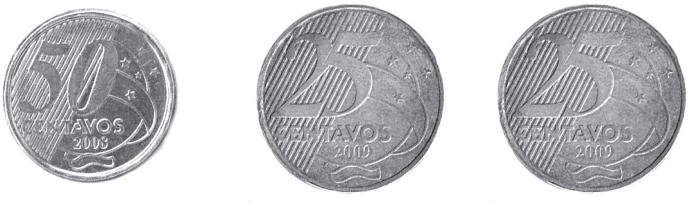
50
CENTAVOS
2009
25
CENTAVOS
2009
25
CENTAVOS
2009

Questão 18

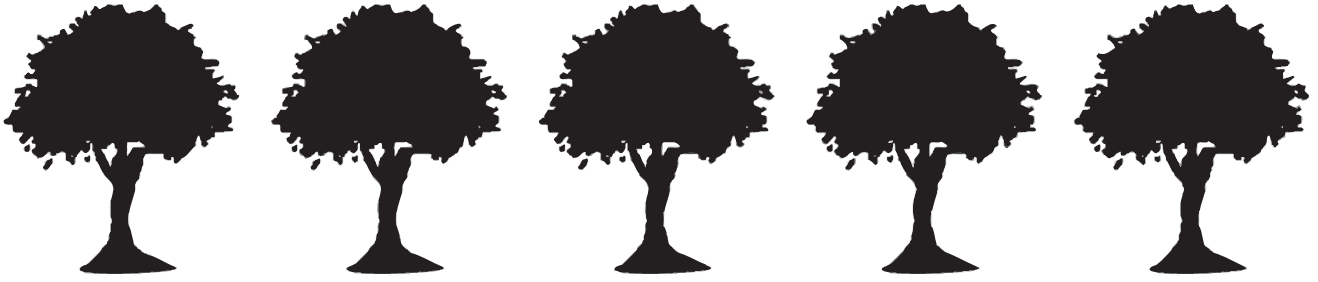

☐ 2

☐ 5

☐ 8

☐ 10

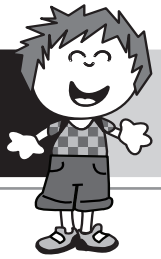

Questão 19

☐ 5

☐ 6

☐ 7

☐ 8

Questão 20

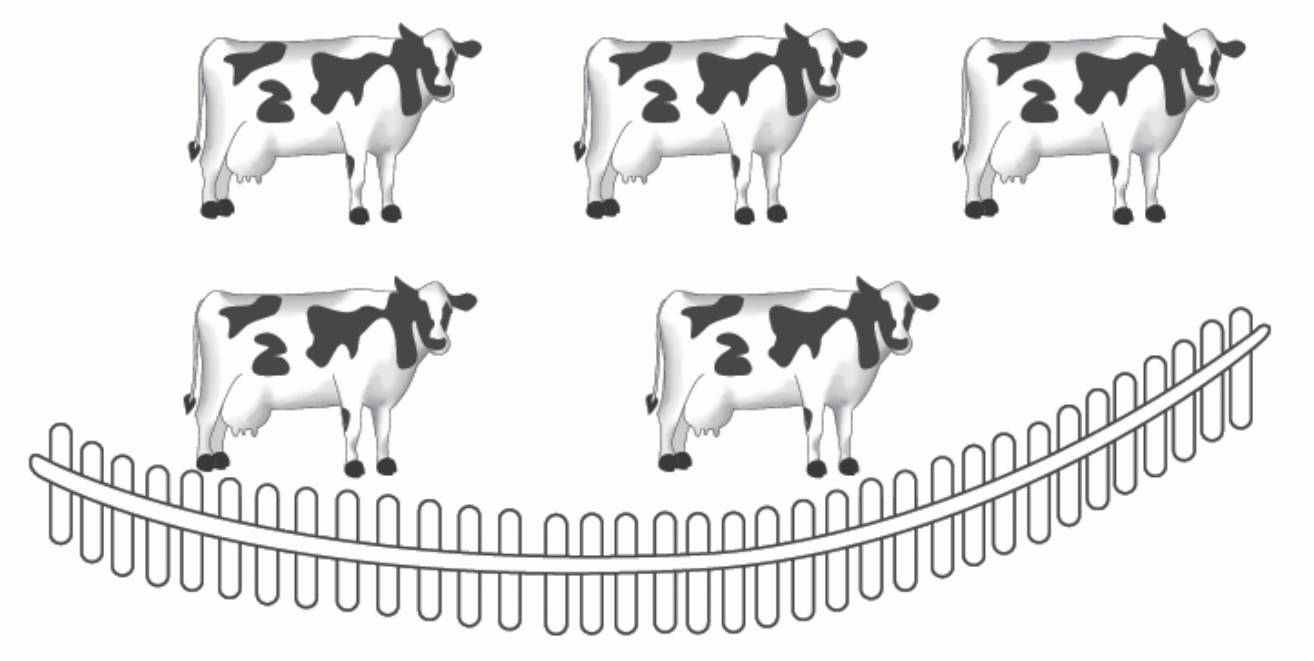

☐ 2

☐ 5

☐ 7

☐ 10